Year 1 Maths Home Learning

This week we have been:

-finding one more and one less with numbers to 50
-comparing lengths and heights

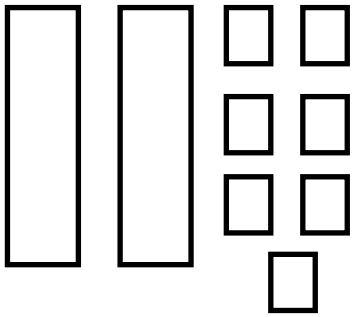

Can you draw to show **1 more** than each of the numbers below? The first one has been done for you.

26

33

45

Can you draw to show **1 less** than the numbers below?

29

50

38

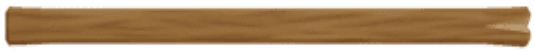

Can you draw a stick **shorter** than the one in the picture?

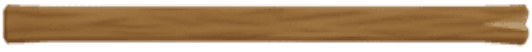

Can you draw a stick **longer** than the one in the picture?