Calculating Cost

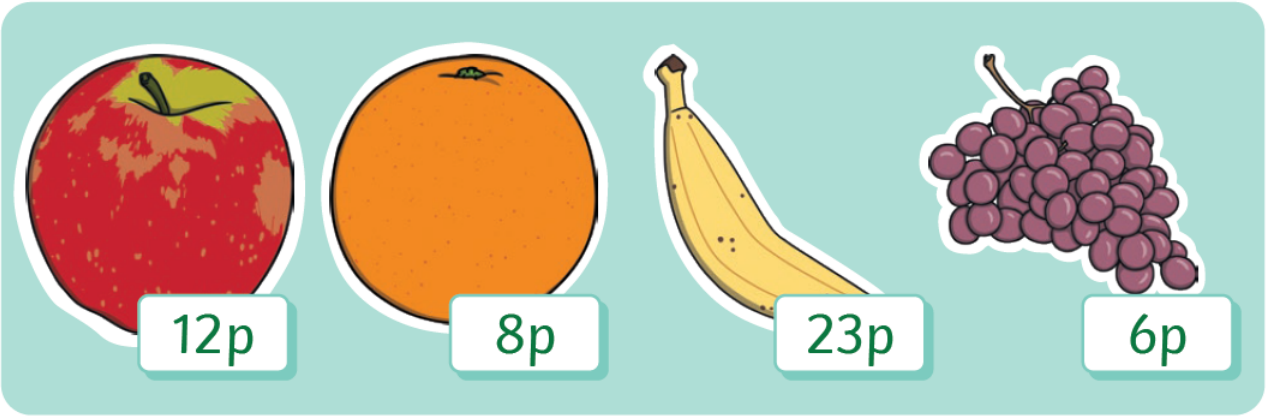

Look at the cost of the fruit.

1)

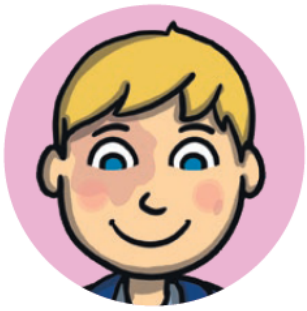

Ned buys the apple and the grapes. How much does he spend?

2)

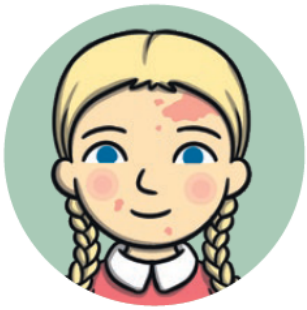

Jess buys an orange and a banana. How much does she spend?

3) How much more does a banana cost than an apple?

4) What is the difference between the cost of an orange and grapes?

True or false? Explain your reasoning.

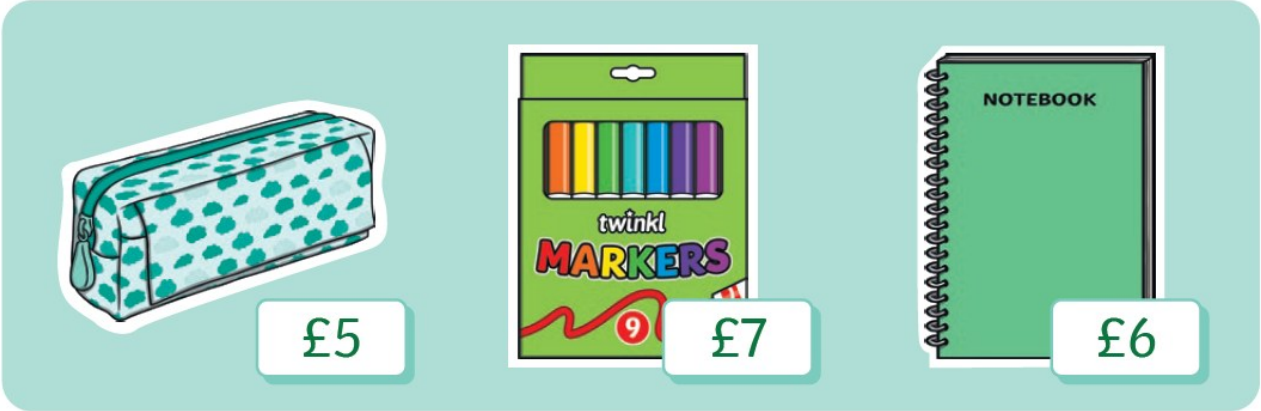

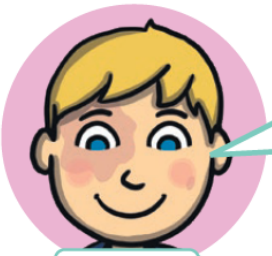

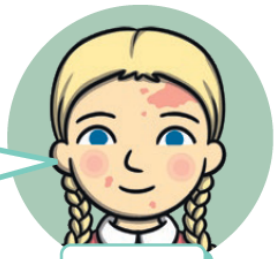

Ned

The pencil case and the notebook cost £10 altogether.

Jess

The markers cost £2 more than the pencil case.

Explain the mistake.

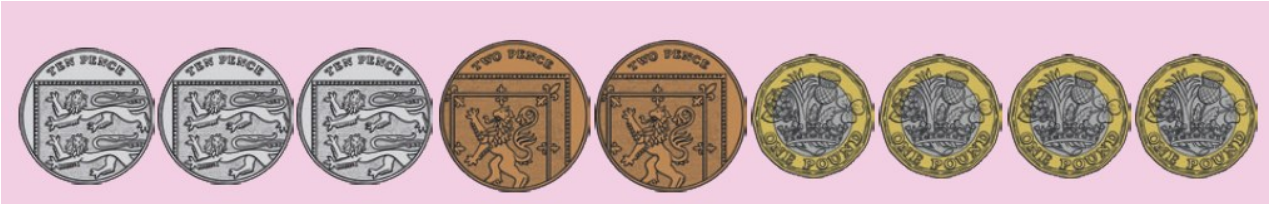

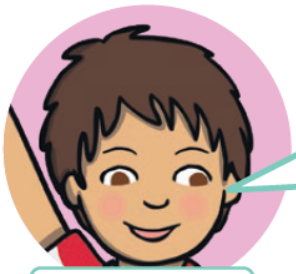

Herbert

There is 38p altogether.

Jess and Ned both bought two items from the shop. What did they buy?

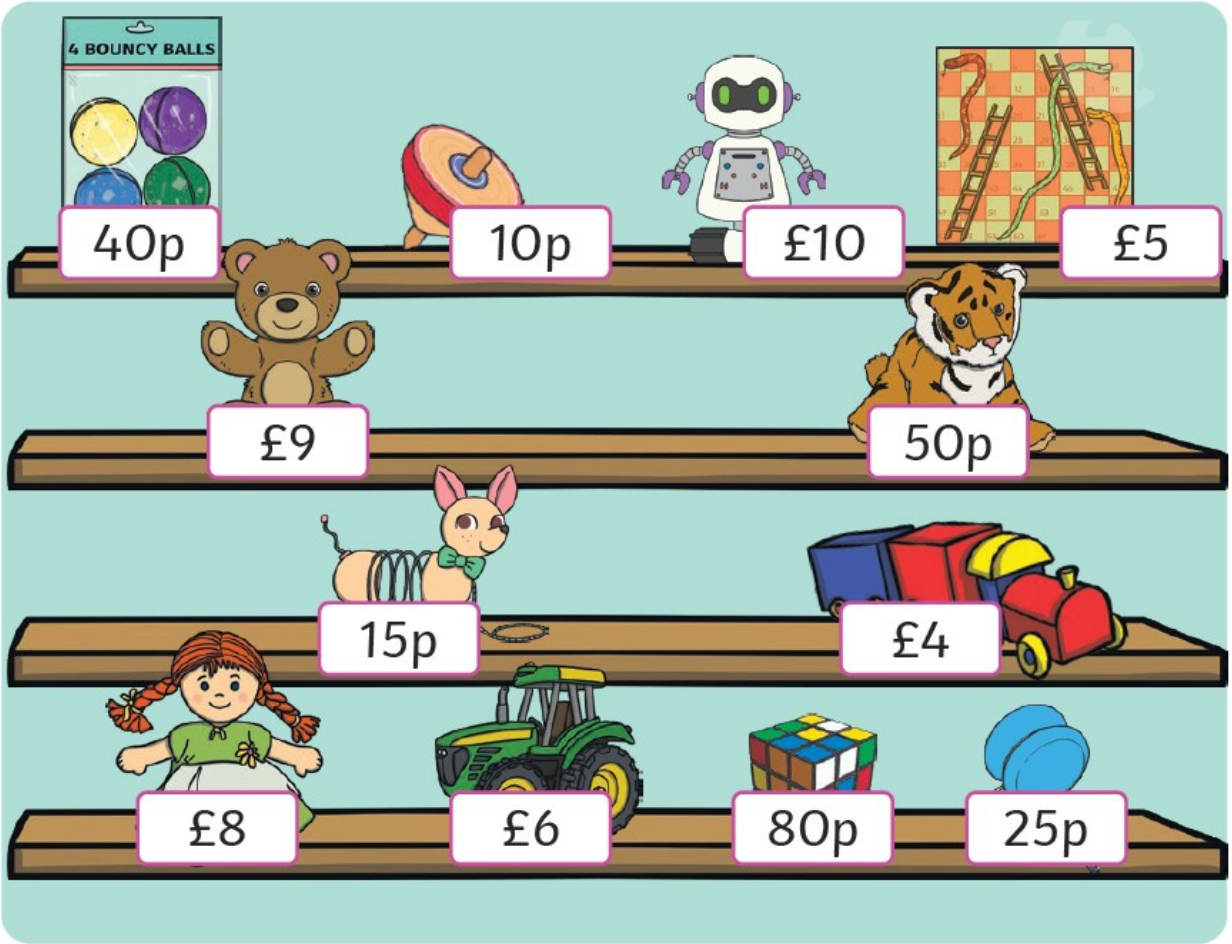

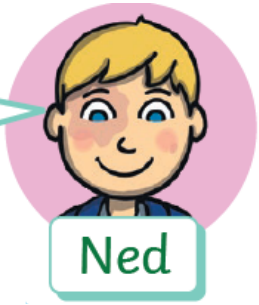

I spent £14.

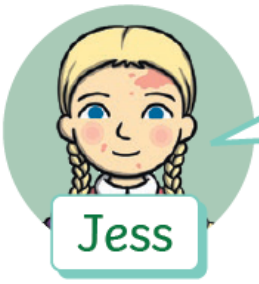

I spent 90p.

Find all possibilities.