Year 1 Maths Home Learning

This week we have been writing number sentences! Look at the parts and use the part whole model to help you write the number sentences.

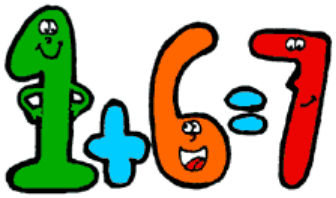

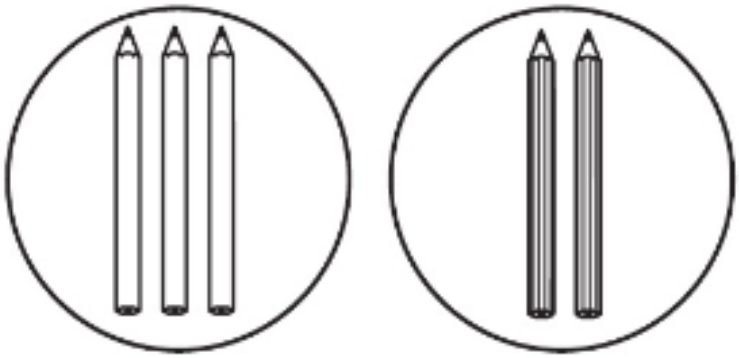

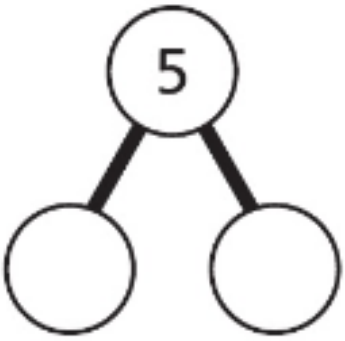

☐ + ☐ = 5

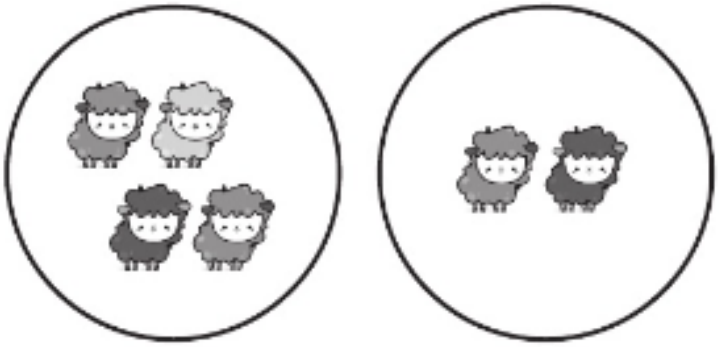

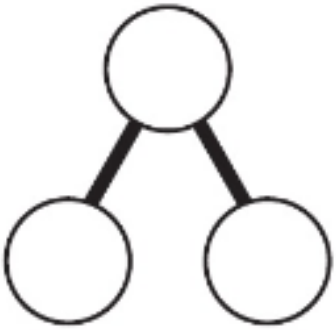

☐ + ☐ = ☐

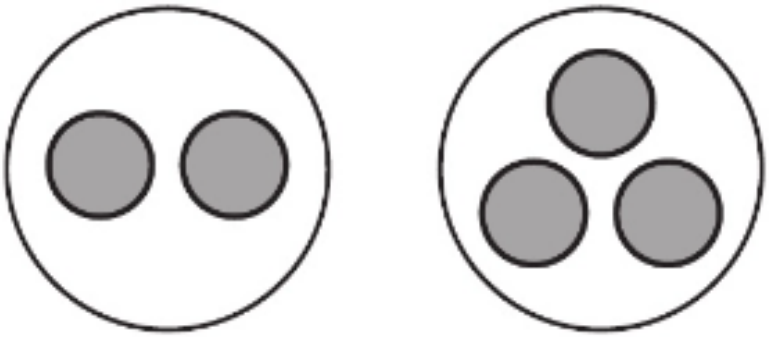

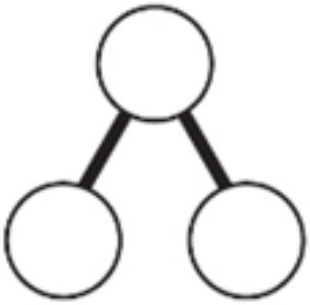

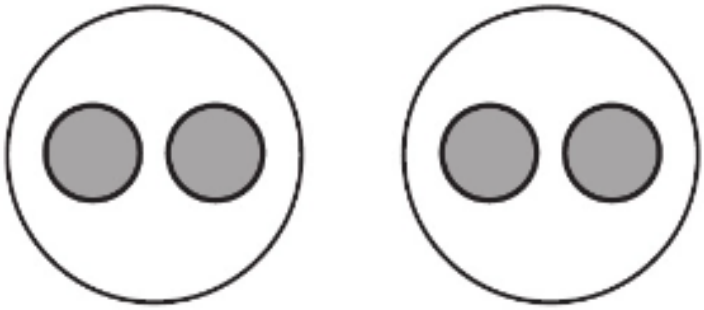

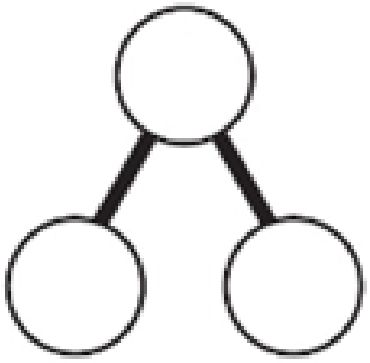

2 + 2 = 4

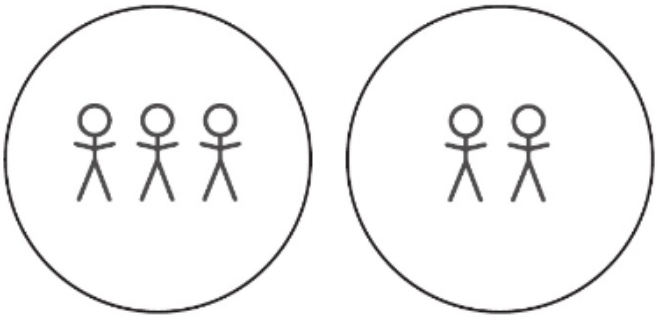

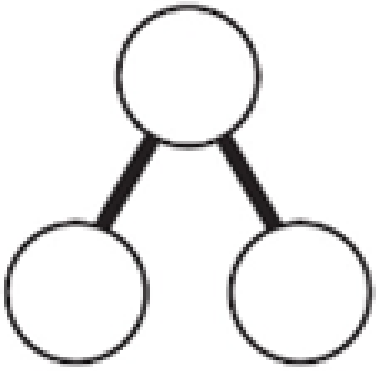

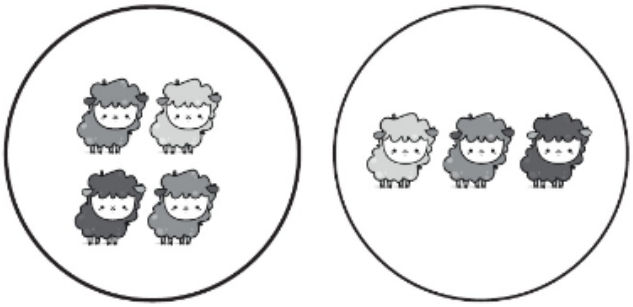

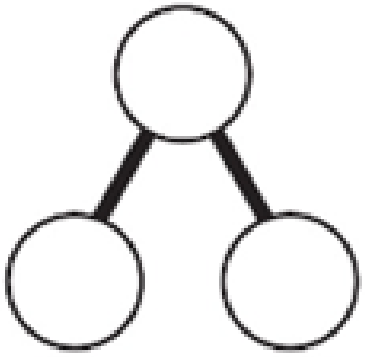

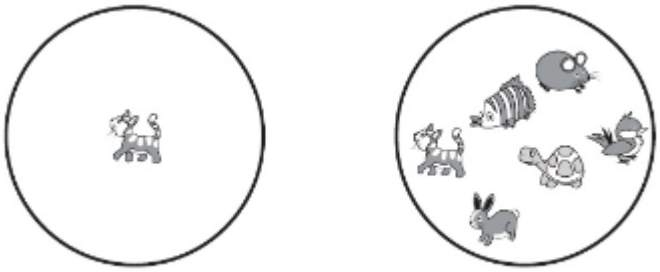

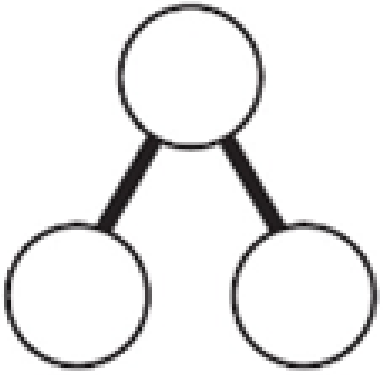