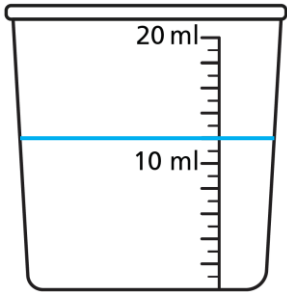
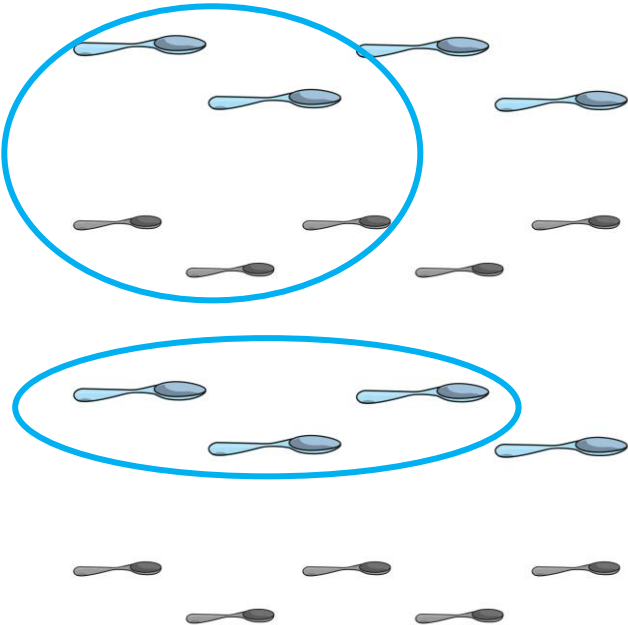
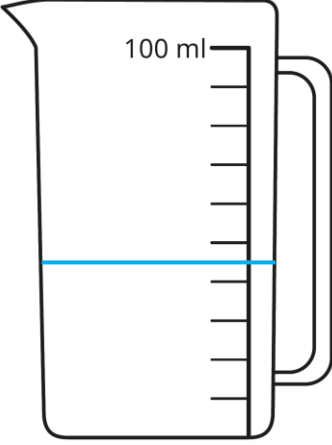



Question	Answer
1	a) 60 ml b) 20 ml c) 85 ml d) 5 ml
2	
3	a) 25 ml b) 30 ml c) 35 ml
4	a) 9 b) two possible answers 
5	multiple possible answers, e.g. Find how many teaspoons or tablespoons of water fill the eggcup.

Y2 – Spring – Block 4 – Step 6 – Measure in millilitres Answers (continued)

Question	Answer
6	 <p>A measuring jug with a scale from 0 to 100 ml. The scale has major markings every 10 ml and minor markings every 2 ml. The label '100 ml' is at the top. A blue line indicates the water level is at the 50 ml mark.</p>
7	 <p>A measuring jug with a scale from 0 to 50 ml. The scale has major markings every 10 ml and minor markings every 2 ml. The label '50 ml' is at the top. A blue line indicates the water level is at the 40 ml mark.</p>