Number line to 10,000

1

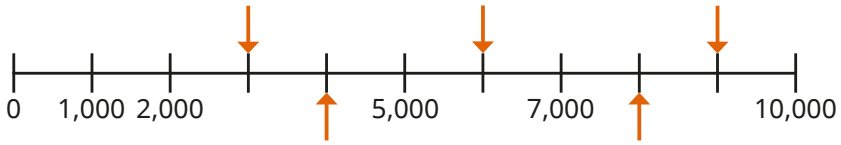

What numbers are the arrows pointing to?

2 What numbers are the arrows pointing to?

a)

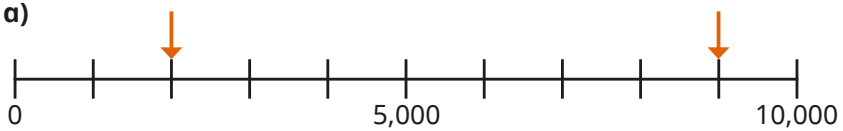

b)

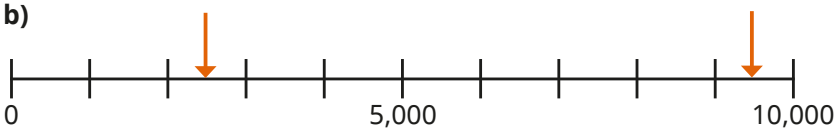

3

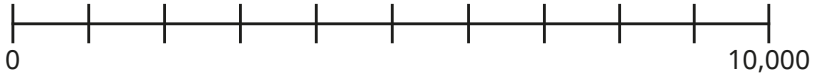

Label the number line with these numbers.

3,000 | 500 | 5,000 | 7,000

4 What numbers are the arrows pointing to?

a)

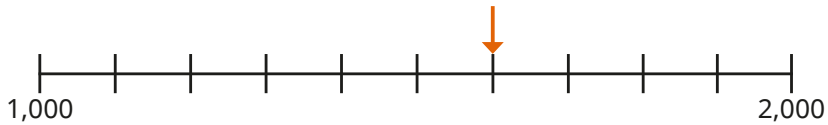

b)

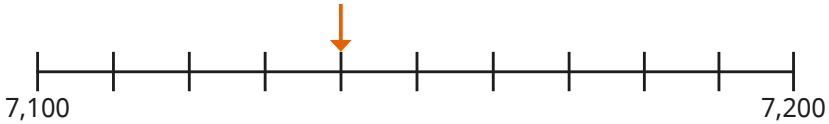

c)

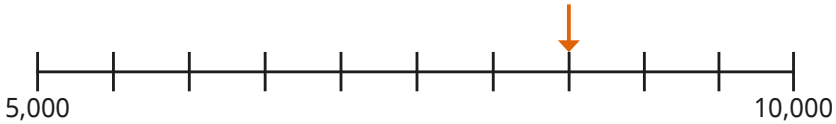

5

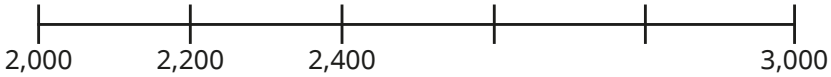

Complete the number line.

6 What numbers are the arrows pointing to?

a)

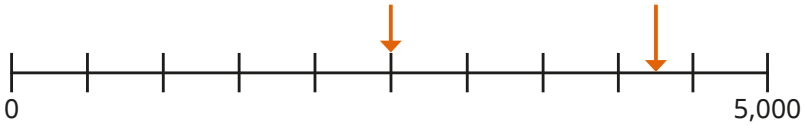

b)

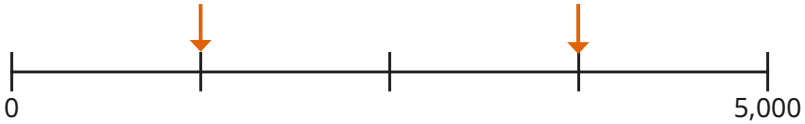

c)

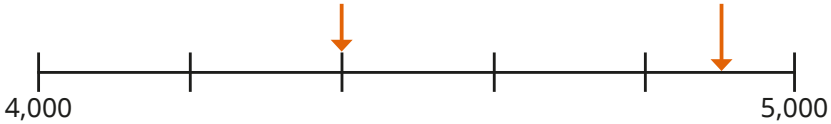

© White Rose Maths 2022

b)

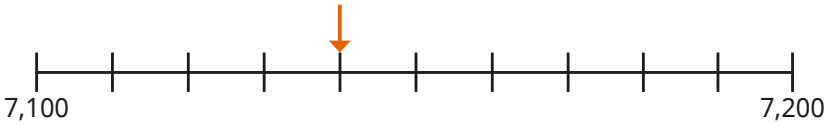

c)

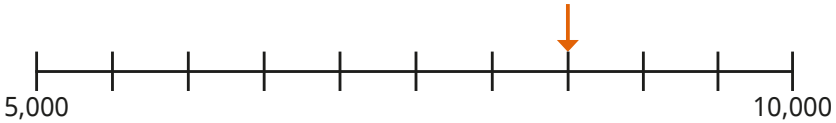

5

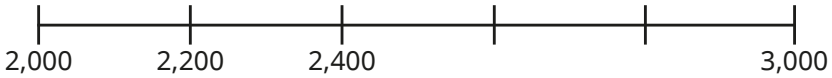

Complete the number line.

6 What numbers are the arrows pointing to?

a)

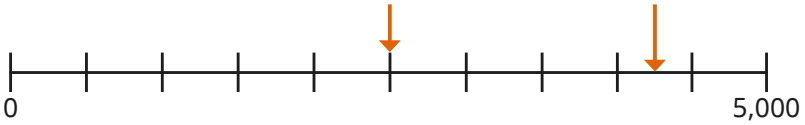

b)

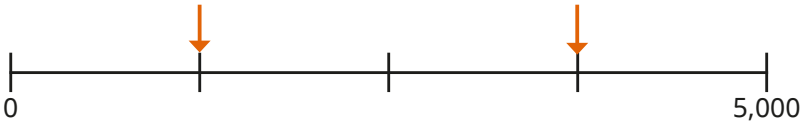

c)

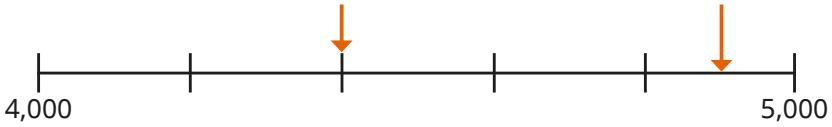

7

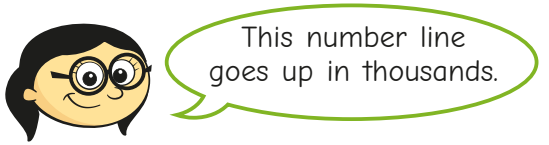

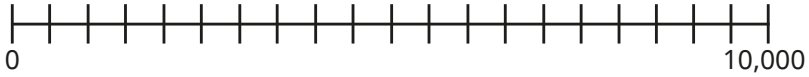

Is Annie correct?

Explain your answer.

8 What could the missing numbers be?

a)

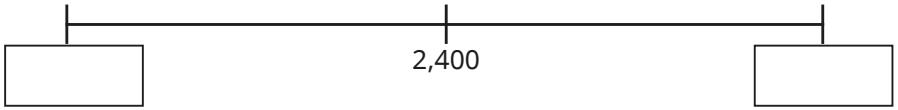

b)

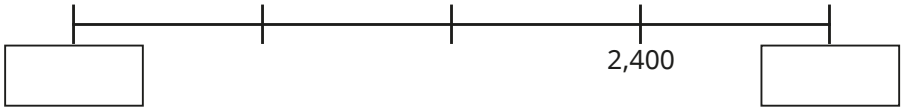

Compare answers with a partner.

© White Rose Maths 2022