
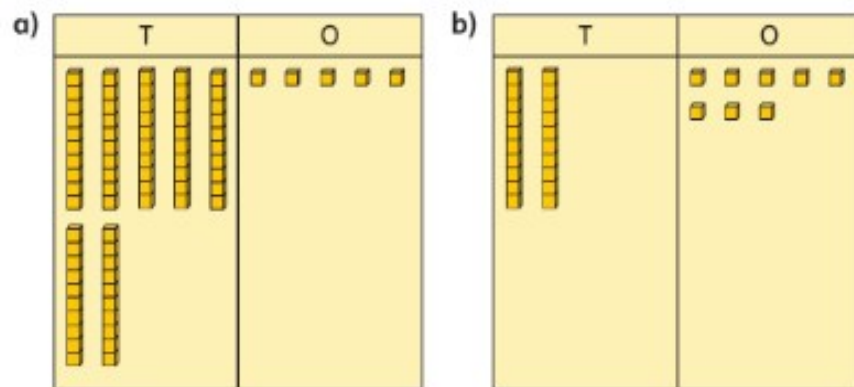


Think together

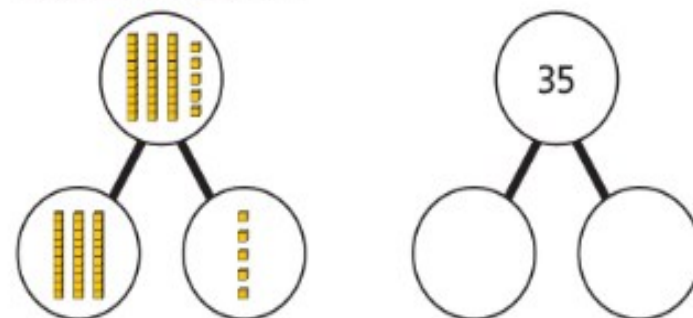
1 How many colour pencils are there?



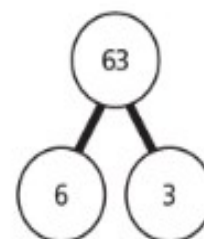
2 What numbers are shown here?



3 a) Complete the part-whole model. Use base 10 equipment to help you.



b) What is the mistake in this part-whole model?



I wonder if I can use the base 10 equipment to help me see what is wrong.



CHALLENGE