Write money using decimals

1

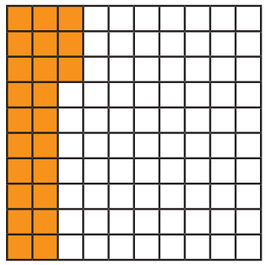

Here is a hundred square.

a) What decimal is shown on the hundred square?

Each small square represents 1p.

b) What is the value of the shaded squares? p

c) What does the whole grid represent?

2

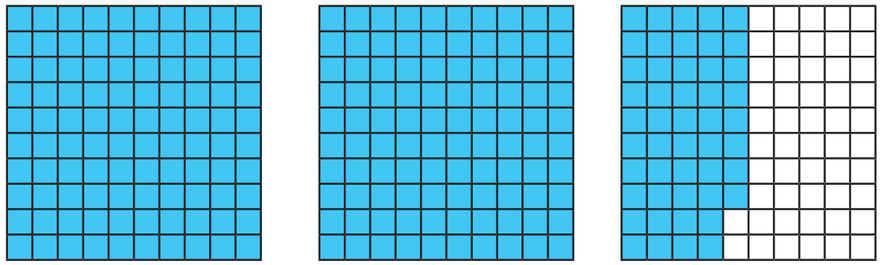

Each hundred square represents £1

What value is shown?

£

3

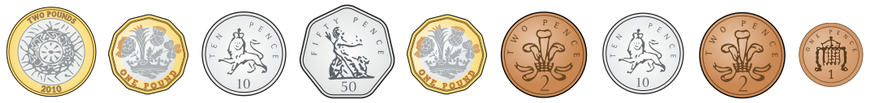

Complete the sentences.

There is pounds.

There is pence.

There is £ and p.

There is £

4 How much money is there?

Write your answers as decimals.

a)

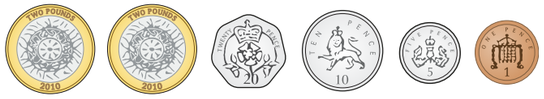

£

b)

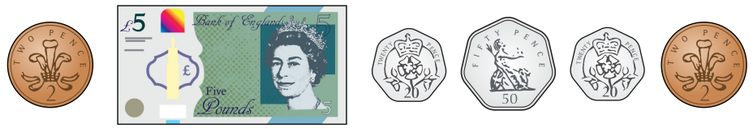

£

5 Draw money to show £6.46

© White Rose Maths 2022

6

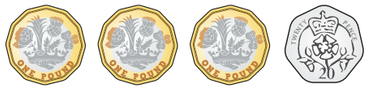

a) Eva has these coins.

How much money does Eva have?

£ ☐

b)

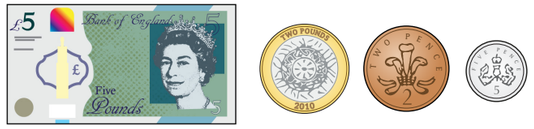

Tommy has this money.

How much money does Tommy have?

£ ☐

c) How much money do Eva and Tommy have altogether?

£ ☐

7 Kim has four coins.

- The coins add to a multiple of 10
- The total amount is more than £1
- All the coins are silver.
- The total is less than £1.50

a) Which four coins could Kim have?

_____

b) How many different combinations can you find?

8

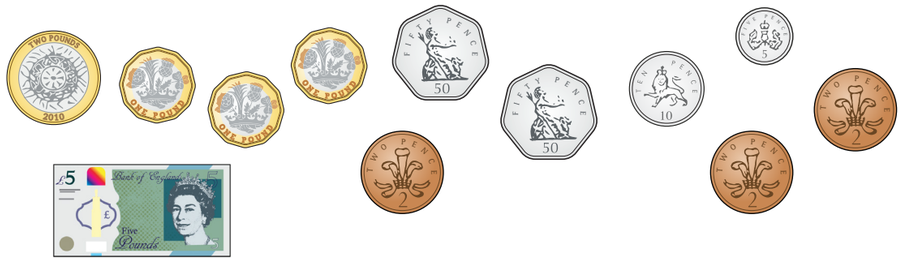

Tiny has this money.

Decide whether Tiny's statements are true (T) or false (F).

Circle your answer and give a reason for your choice.

a)

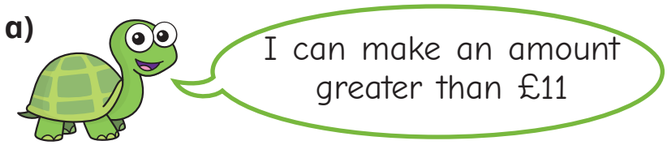

T **F**

_____

b)

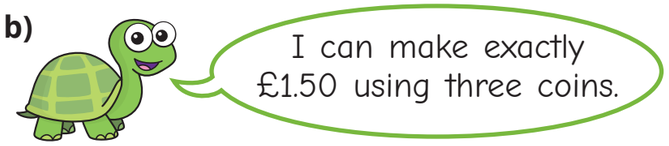

T **F**

_____

c)

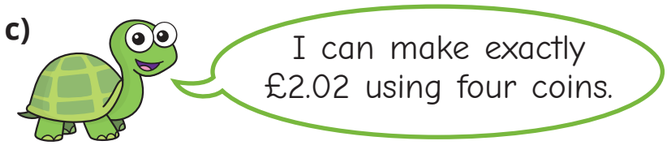

T **F**

_____

d)

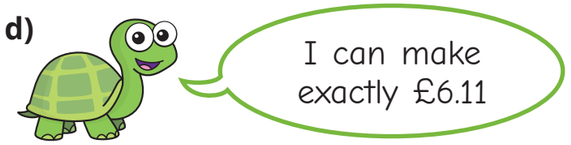

T **F**

_____

© White Rose Maths 2022