Year 1 Maths Home Learning

This week we have been finding half and quarter of shapes and amounts. Have a go at the challenges below.

1 Which pizza is cut into halves?

A 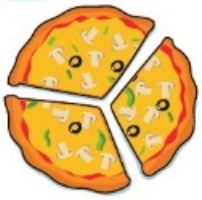

B 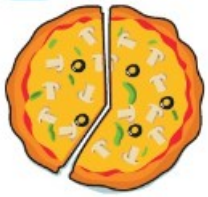

C 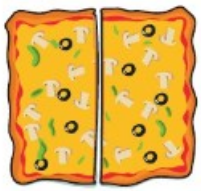

D 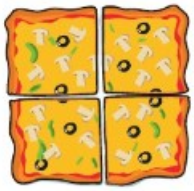

2

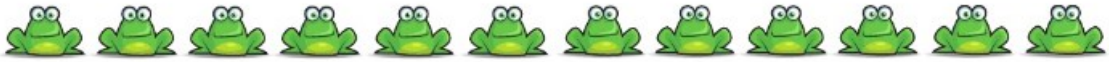

There are 12 frogs. Half are male.

How many are male?

A 10 B 6 C 2 D 12

3 Which window is not split into quarters?

A 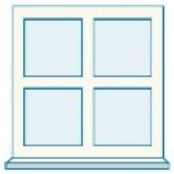

B 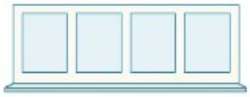

C 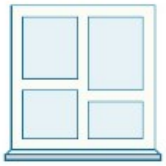

D 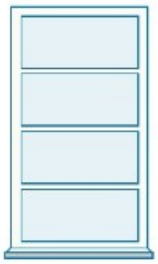

Think!

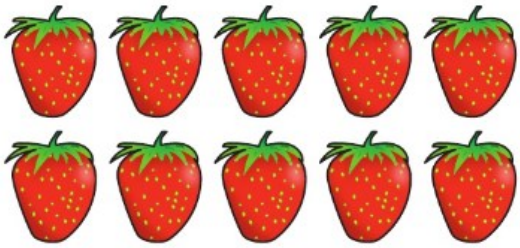

Luke says, 'I would like half of them.'

Eva says, 'I would like a quarter, please.'

Luke works out half, but Eva is stuck.

Can you explain why?