Year 1 Maths Home Learning

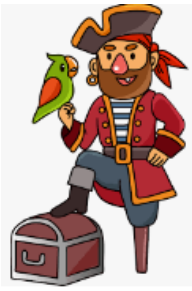

This week we have been learning how to count in steps of 2, 5 and 10.

Have a go at these step counting challenges:

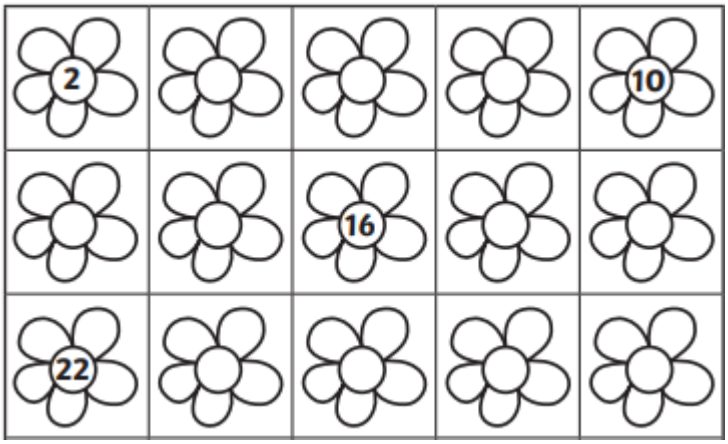

How many bananas? Count in 5s to find out!

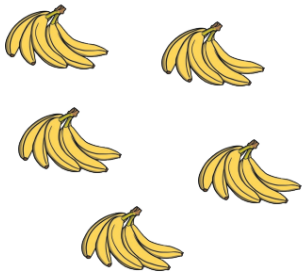

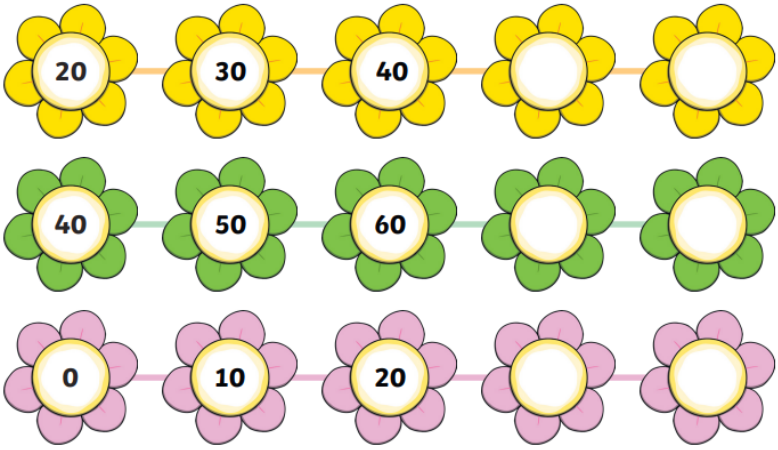

How many pencils?

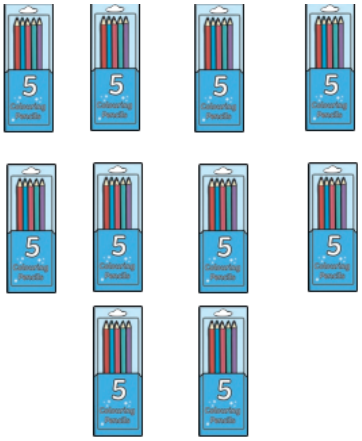

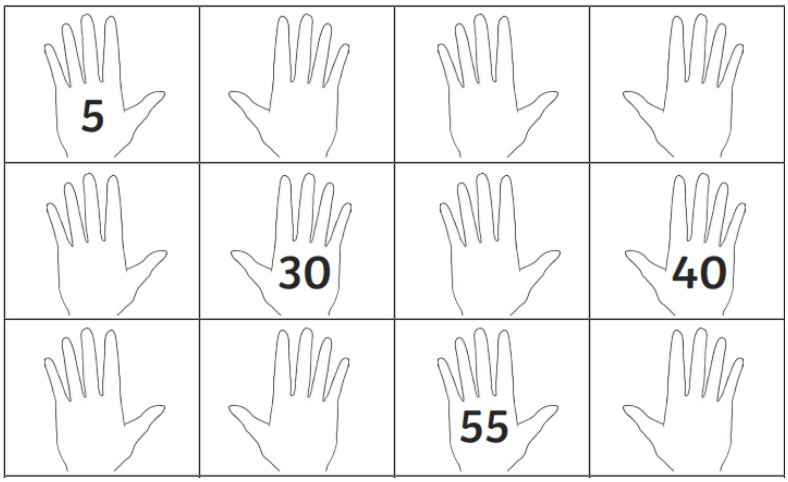

How many grapes?

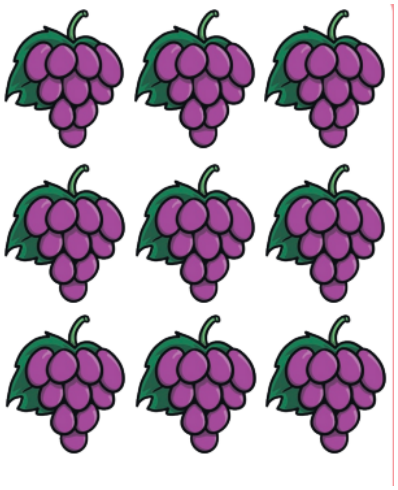