Perimeter of rectilinear shapes

1

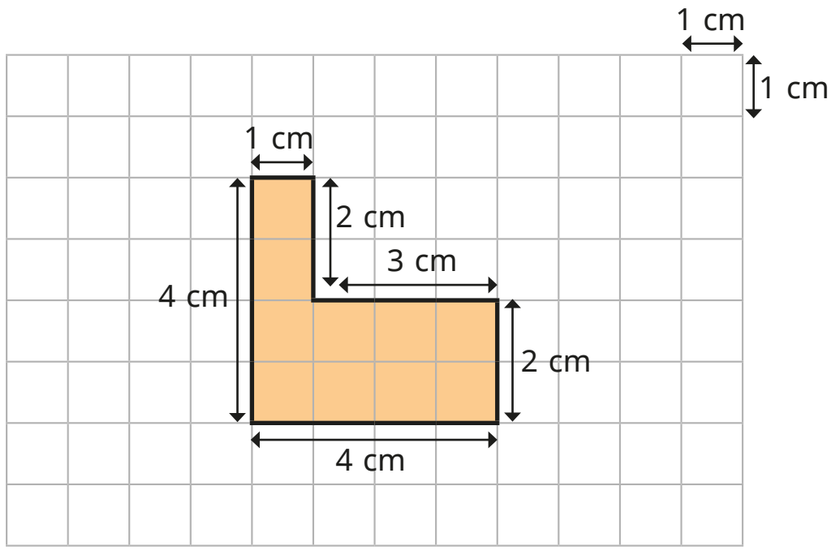

A rectilinear shape is drawn on a squared grid.

a) How many sides does the shape have? ☐

b) How many side lengths do you need to add together to work out the perimeter of the shape? ☐

c) Work out the perimeter of the shape. ☐ cm

Why is the number of sides important?

2

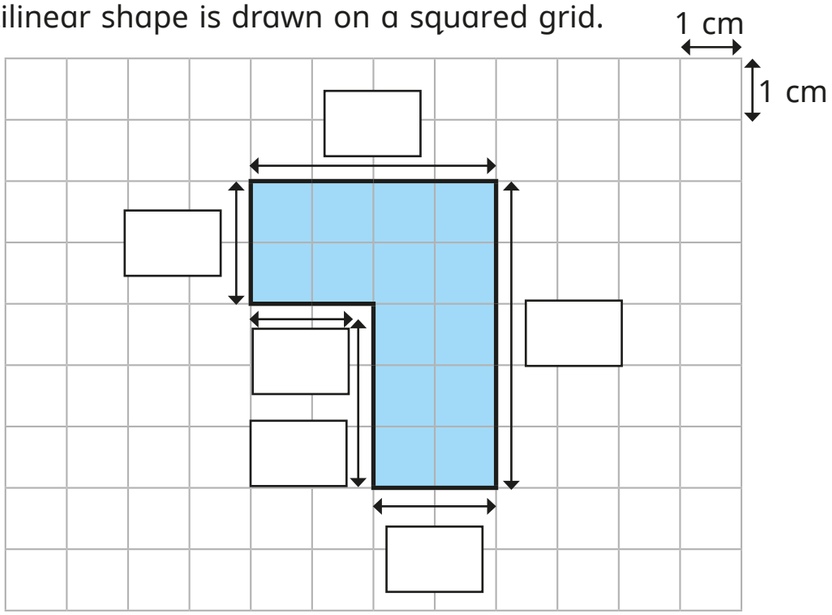

A rectilinear shape is drawn on a squared grid.

a) Label the side lengths on the shape.

b) How many side lengths do you need to add together to find the perimeter of the shape? ☐

How do you know?

c) What is the perimeter of the shape? ☐ cm

3 Work out the perimeters of the shapes.

a)

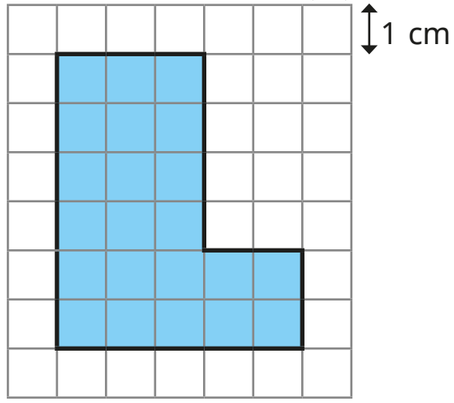

☐ cm

b)

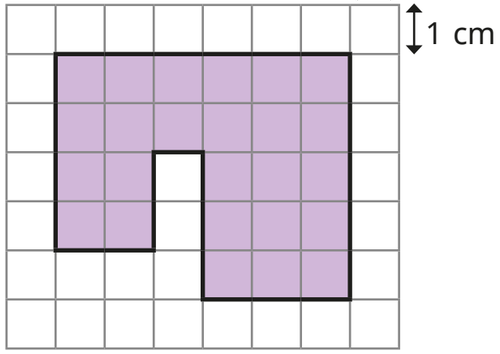

☐ cm

© White Rose Maths 2022

4 Work out the perimeters of the shapes.

a)

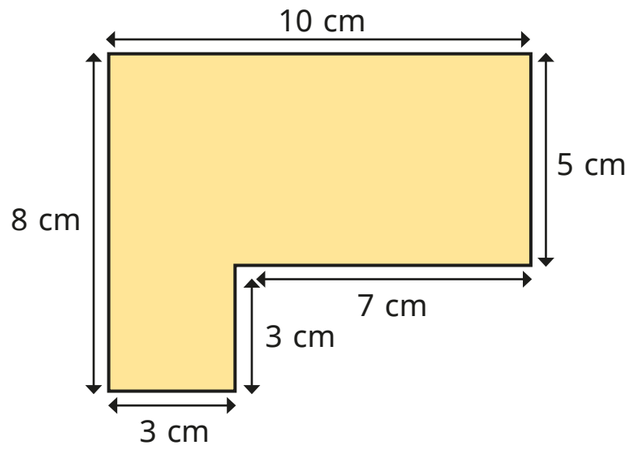

cm

b)

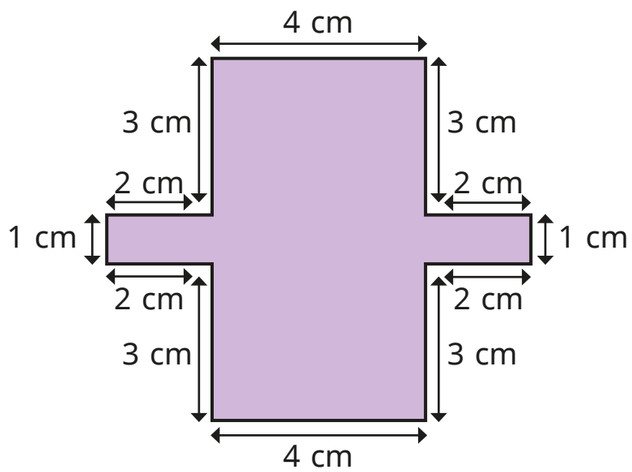

cm

c)

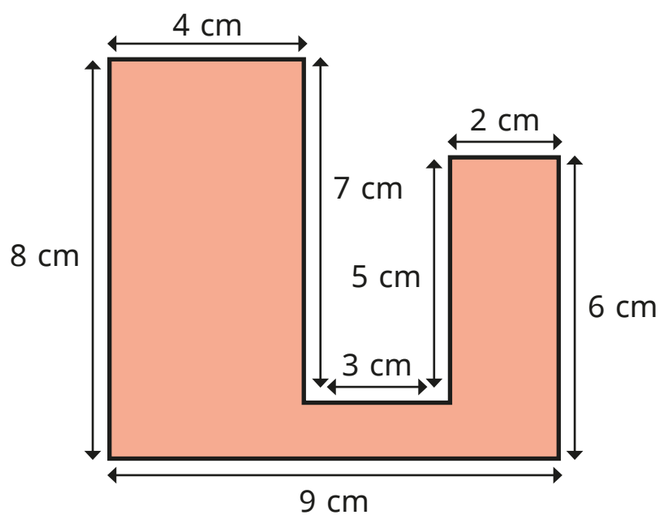

cm

5

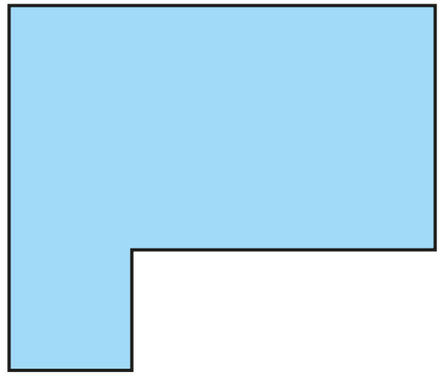

Measure the lengths of the sides.

What is the perimeter of the shape?

6

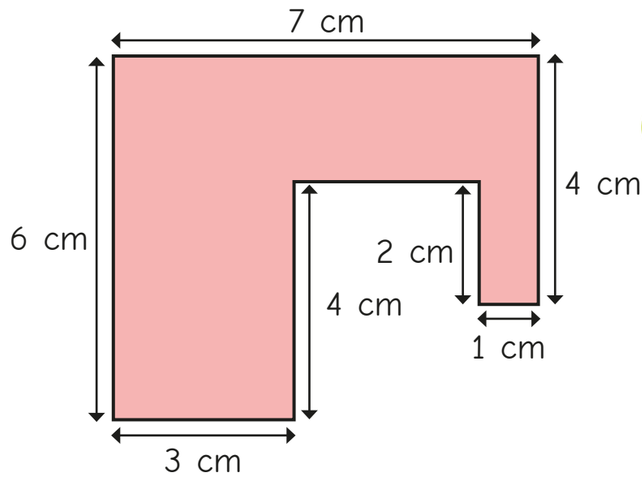

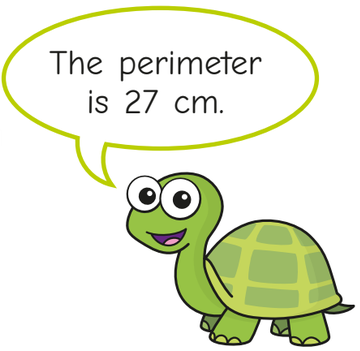

Tiny has worked out the perimeter of this shape.

What mistake has Tiny made?

© White Rose Maths 2022