13.01.23 Year 2 Maths– This week we have named many 2D shapes. We can count the sides and vertices too!

Can you remember the names? How many shapes can you find at home?

Shape	Name	Vertices	Sides

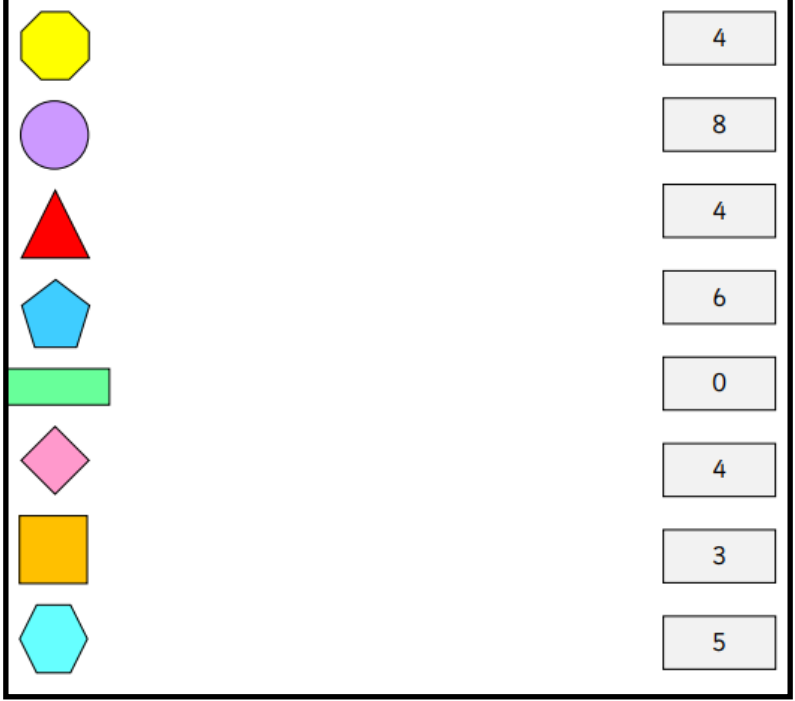

Match the shapes to the correct number of vertices.