Is this true or false? Can you explain why?

True or False?

Draw pictograms (2,5 & 10)

The tally chart and the pictogram both show the same thing.

Pencils	
Red	𝍸 𝍸 𝍸 𝍸
Blue	𝍸 𝍸
Green	𝍸 𝍸 𝍸 𝍸
Brown	𝍸 𝍸 𝍸

Colours	
Red	■ ■ ■ ■
Blue	■ ■
Green	■ ■ ■ ■
Brown	■ ■ ■

■ = 10 pencils

White

True or False?

Interpret pictograms (2, 5 & 10)

The pictogram is correct.

● = 2 people

Favourite Sports		Total
Football	● ● ● ●	4
Rugby	● ● ● ● ●	5
Gymnastics	● ●	2
Swimming	● ● ●	3

White

True or False?

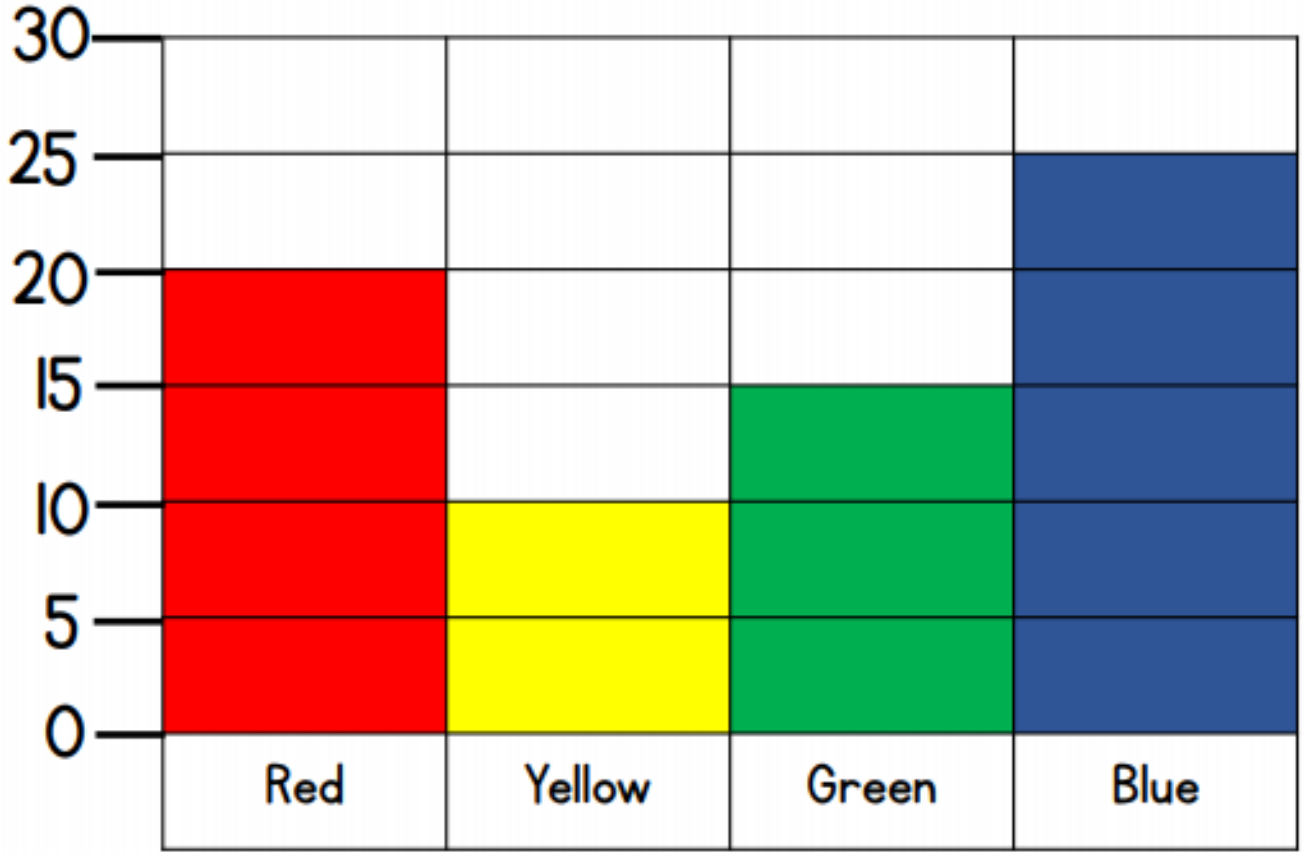

The blue team have 15 more points than the yellow team.